SREE VIDYANIKETHAN International School

Class _ PPI Subject_ Mathematics Name _____

SUBJECT ENHANCEMENT MATERIAL

Write the Numbers 1 TO 20:

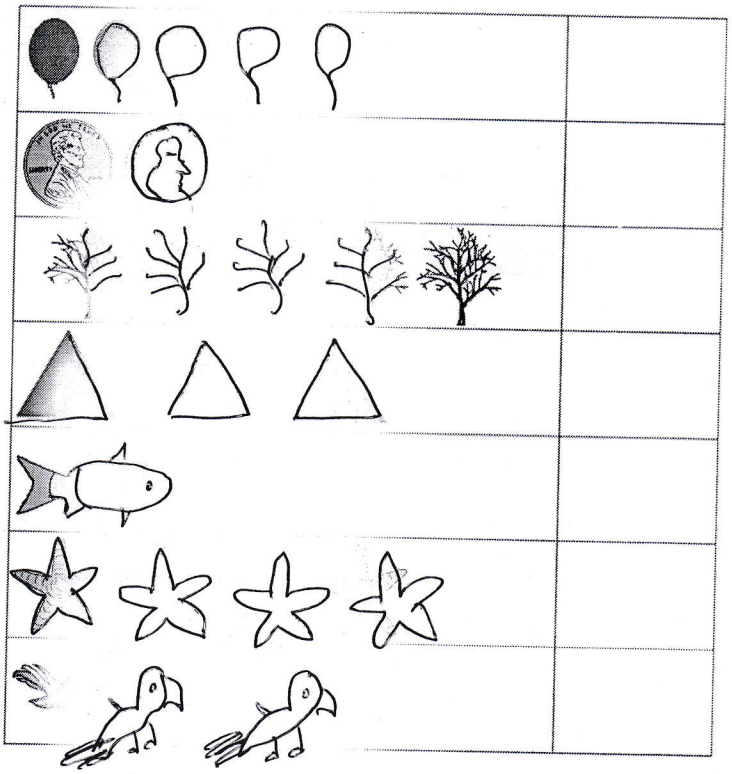

Count and

SREE VIDYANIKETHAN
International School

Match the following:

3	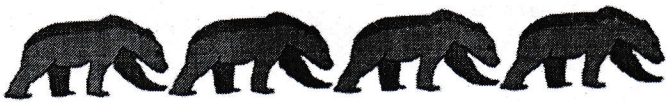
4	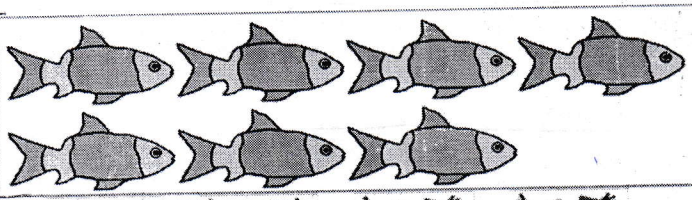
5	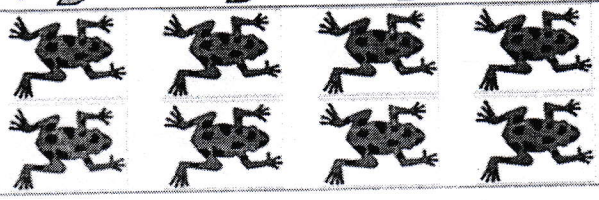
6	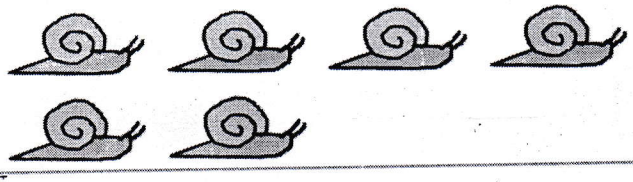
7	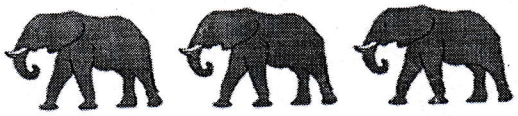
8	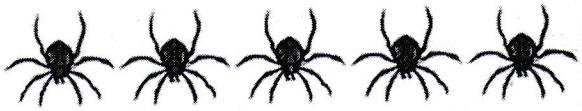

Write the following Numbers:

1 __ 3 __ 5 __ 7 __ 9 __

SREE VIDYANIKETHAN International School

Count and Circle :-

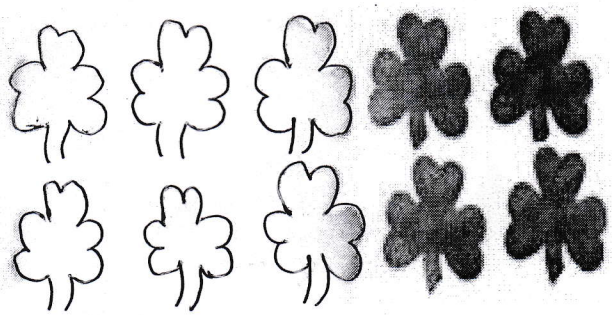

10 6 8

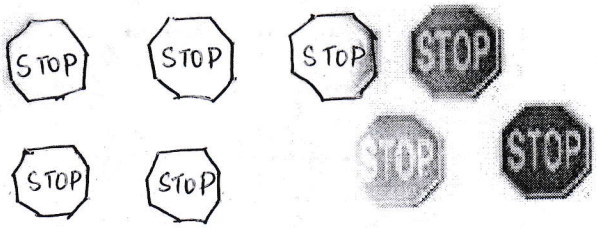

7 8 9

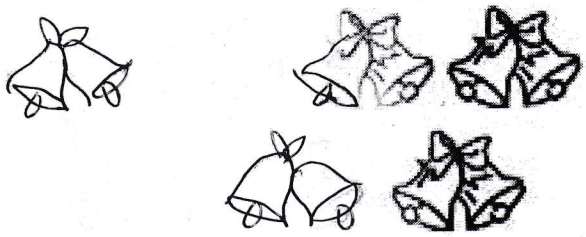

6 7 5

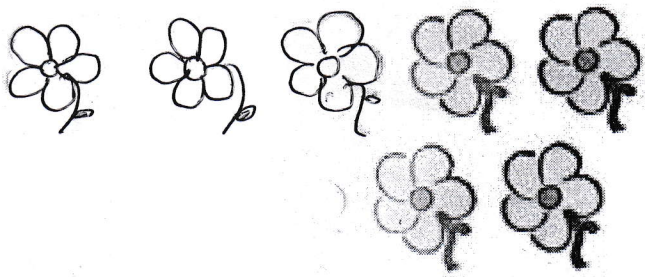

8 7 9

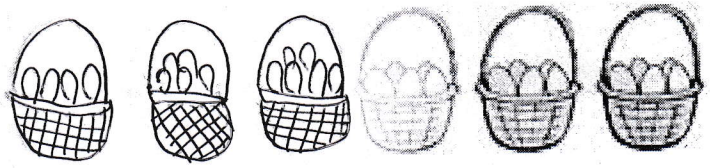

6 9 8

SREE VIDYANIKETHAN
International School

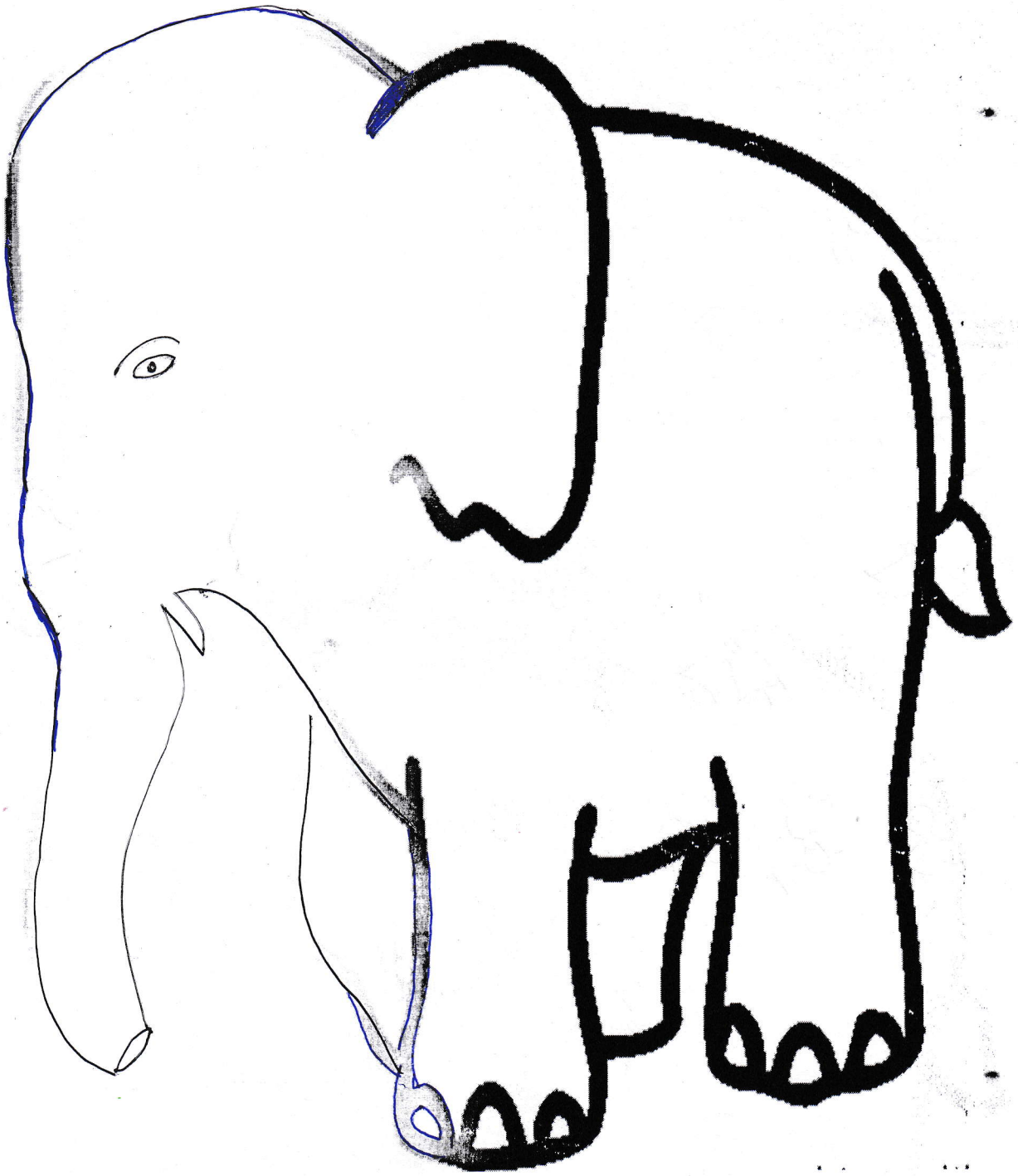

colour the picture :

SREE VIDYANIKETHAN
International School

Class _ PPI Subject_ English Name ___ _____

SUBJECT ENHANCEMENT MATERIAL

Write the Alphabets from A TO Z:

Write the first letter of a picture:

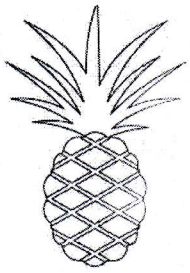

_____

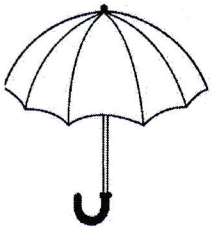

_____

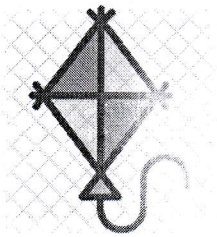

_____

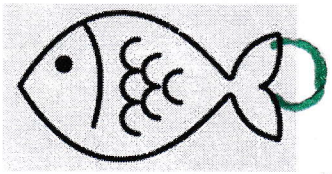

_____

SREE VIDYANIKETHAN
International School

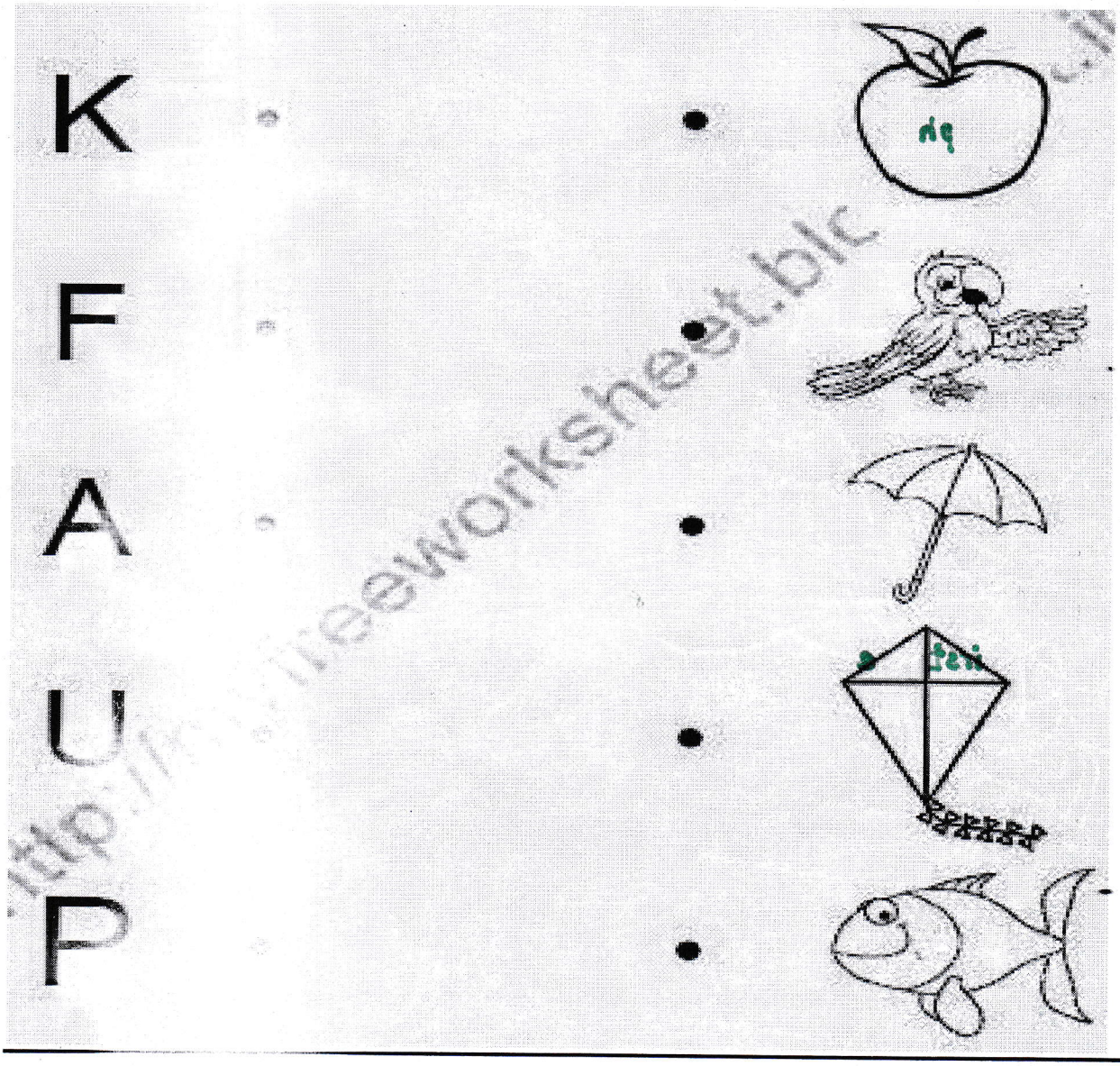

Match the following:

Missing Alphabets:

A ___ C ___ E ___ G ___ I

SREE VIDYANIKETHAN
International School

Circle the Alphabet related to the picture :

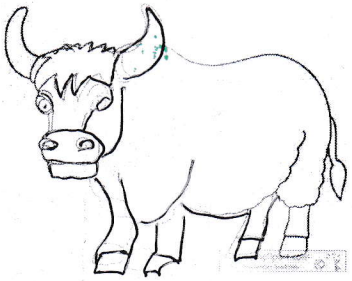

X Y Z

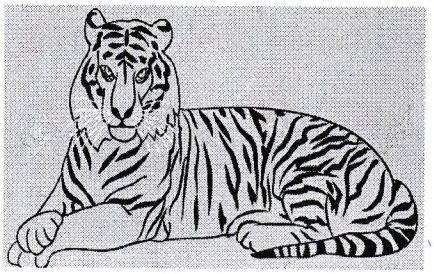

Q R T

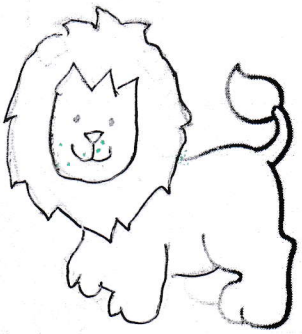

L I J

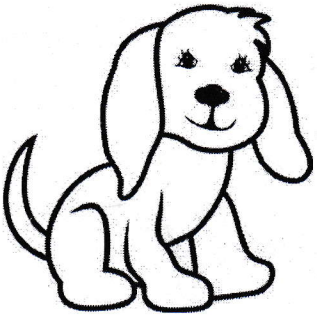

E F D

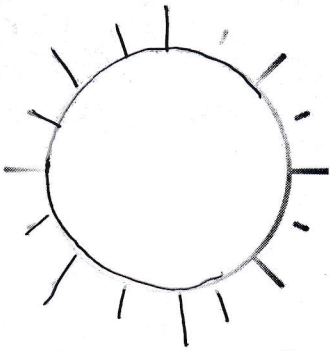

R T S

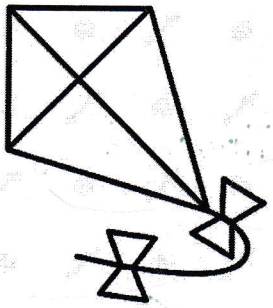

M O K

SREE VIDYANIKETHAN
International School

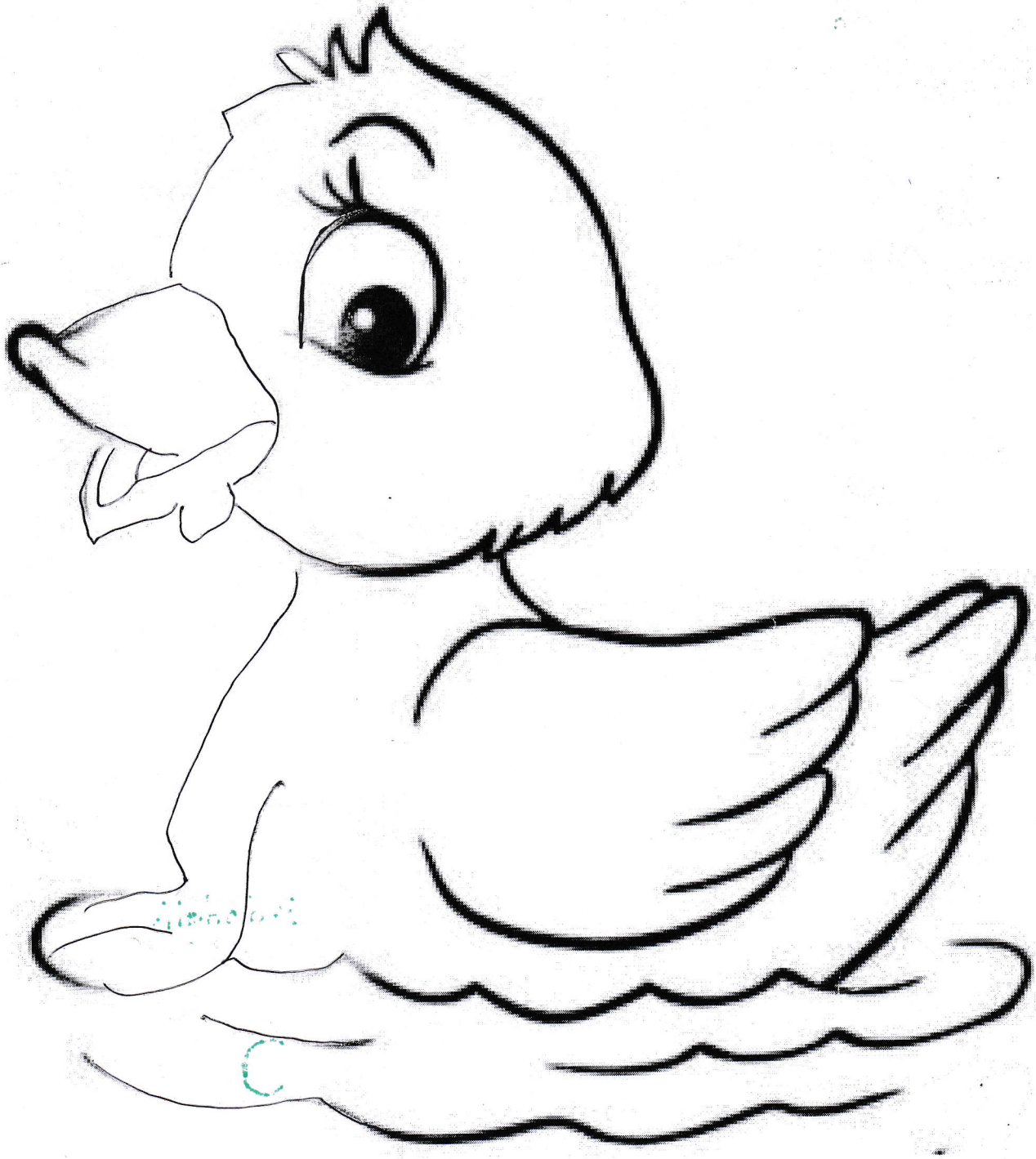

Colour the picture: